DIREZIONE DIDATTICA STATALE "A. D'ANDRADE"
PAVONE CANAVESE

SCUOLA PRIMARIA STATALE DI ……

PROVE DI VERIFICA DI MATEMATICA

CLASSE I ANNO SCOLASTICO ……

I QUADRIMESTRE

ALUNNO/A……

Tempo a disposizione per la prova: ……. minuti

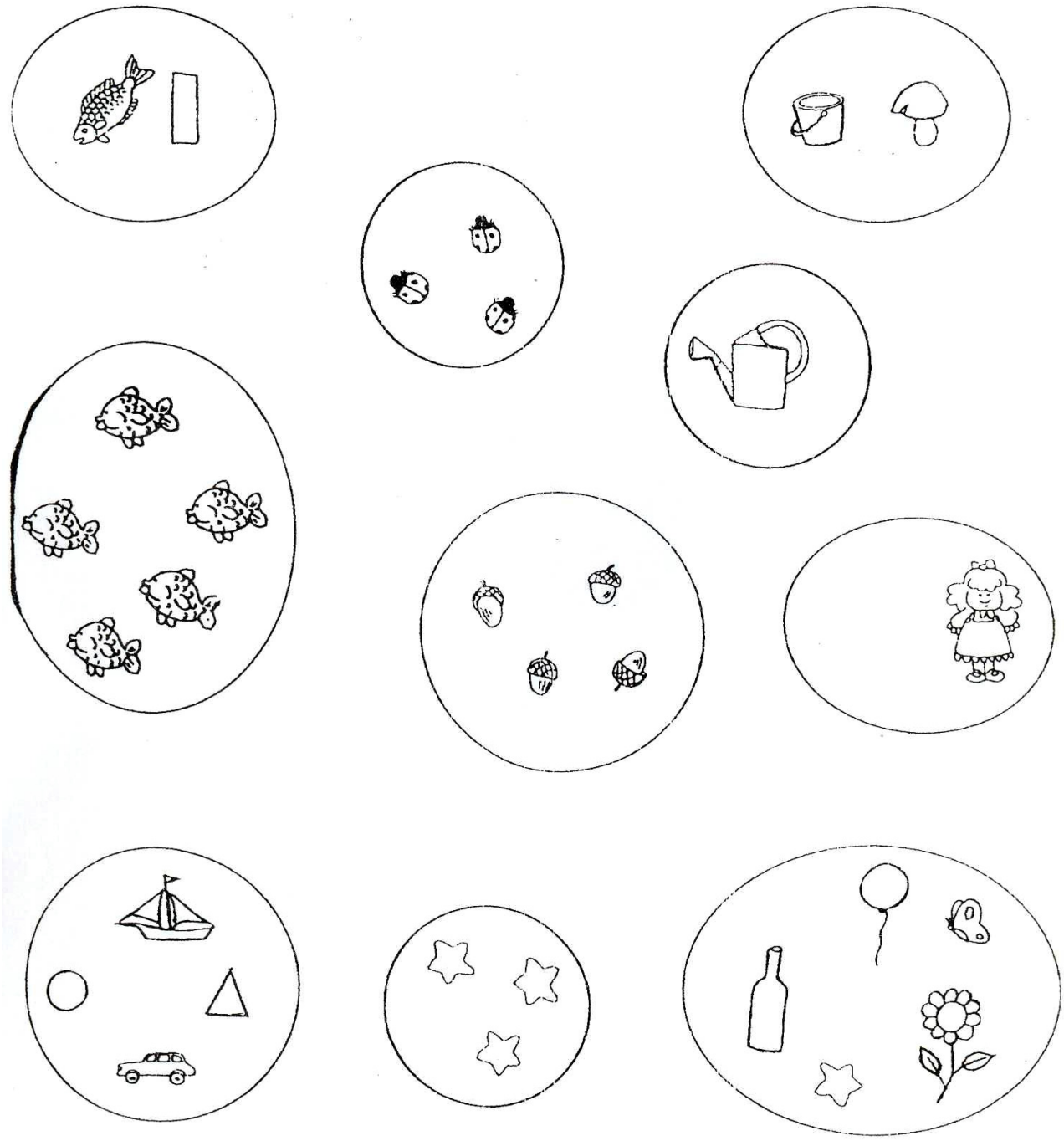

COLLEGA CON LO STESSO COLORE GLI INSIEMI EQUIPOTENTI (UGUALMENTE NUMEROSI)

Tempo a disposizione per la prova: ……. minuti

FORMA UN INSIEME MENO NUMEROSO E UN INSIEME PIÙ NUMEROSO DI QUELLO DATO

MENO NUMEROSO		PIU' NUMEROSO
	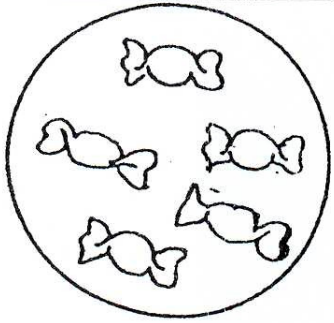	
	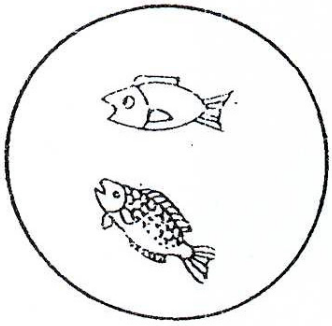	
	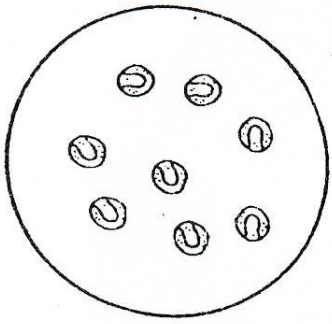	
	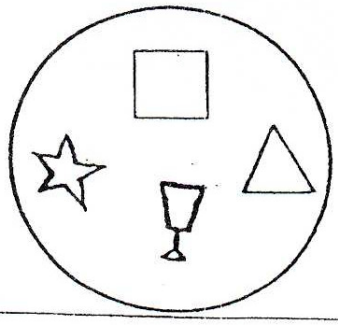	

Tempo a disposizione per la prova: ……. minuti

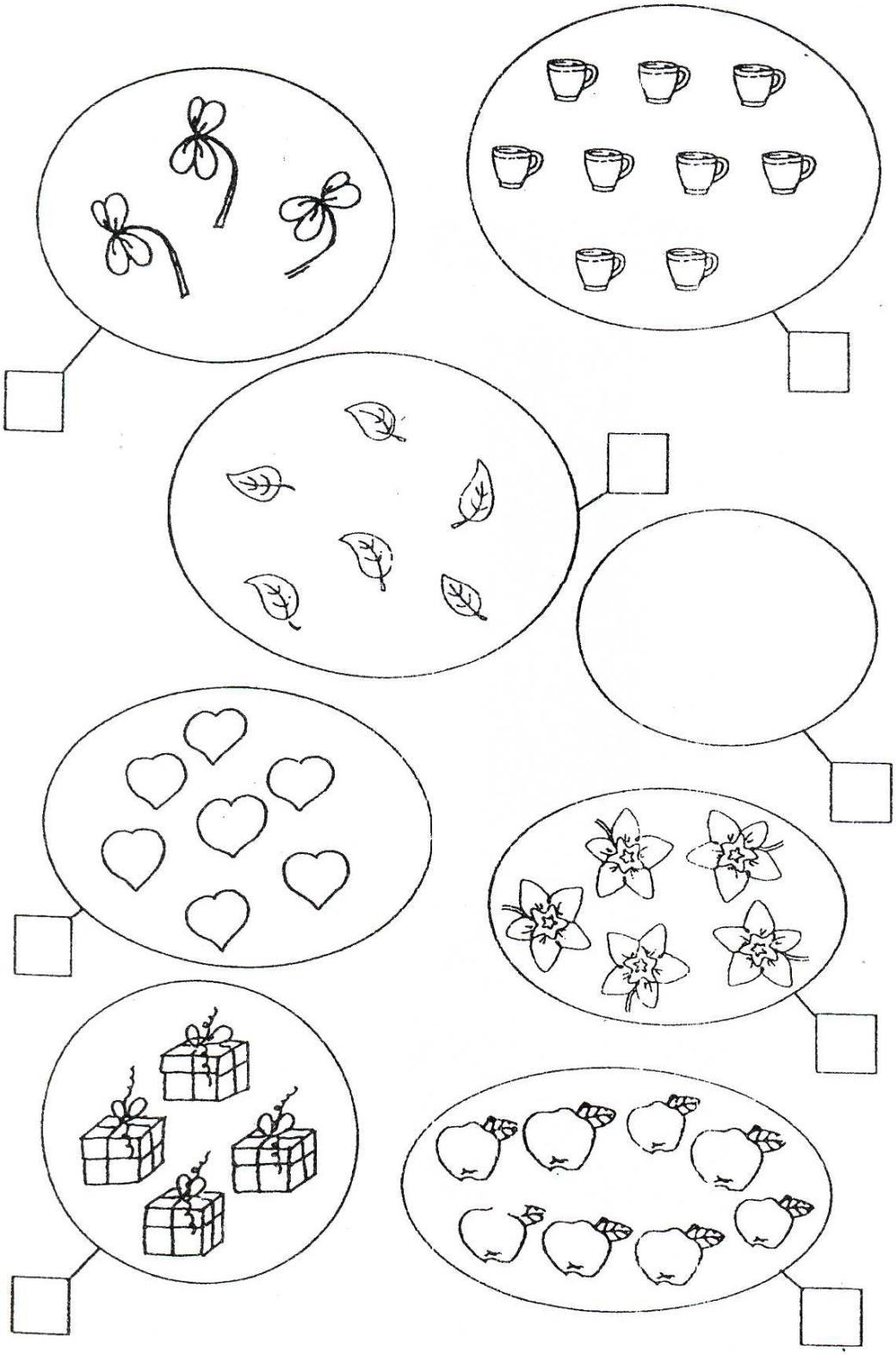

CONTA E SCRIVI IL NUMERO

Tempo a disposizione per la prova: ……. minuti

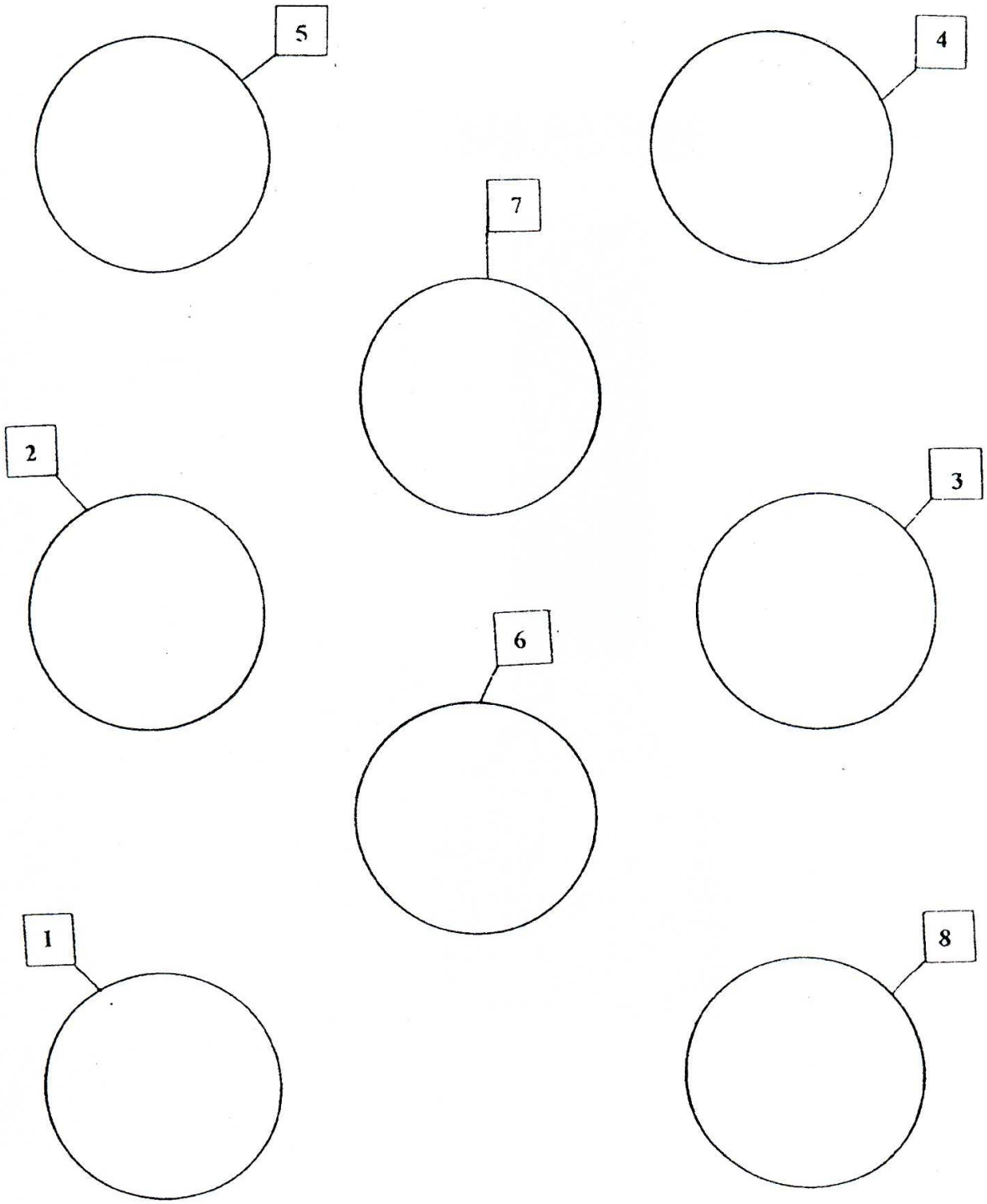

OSSERVA IL CARTELLINO E DISEGNA

Tempo a disposizione per la prova: ……. minuti

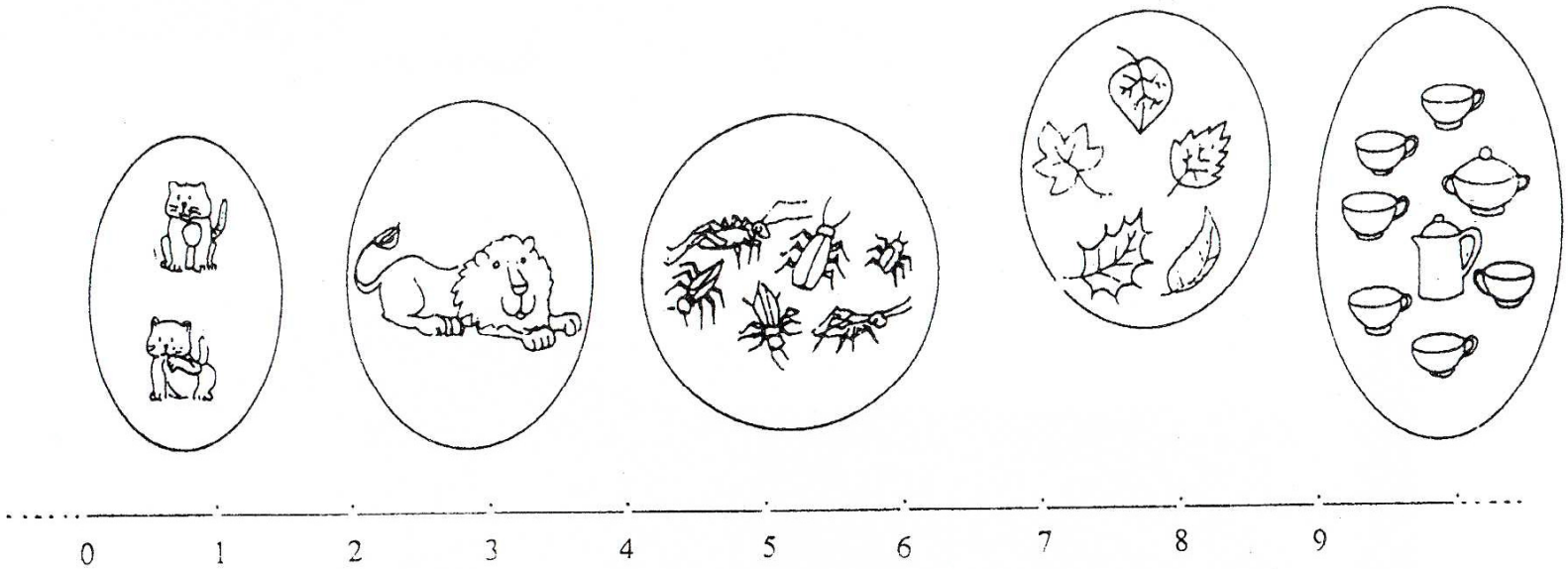

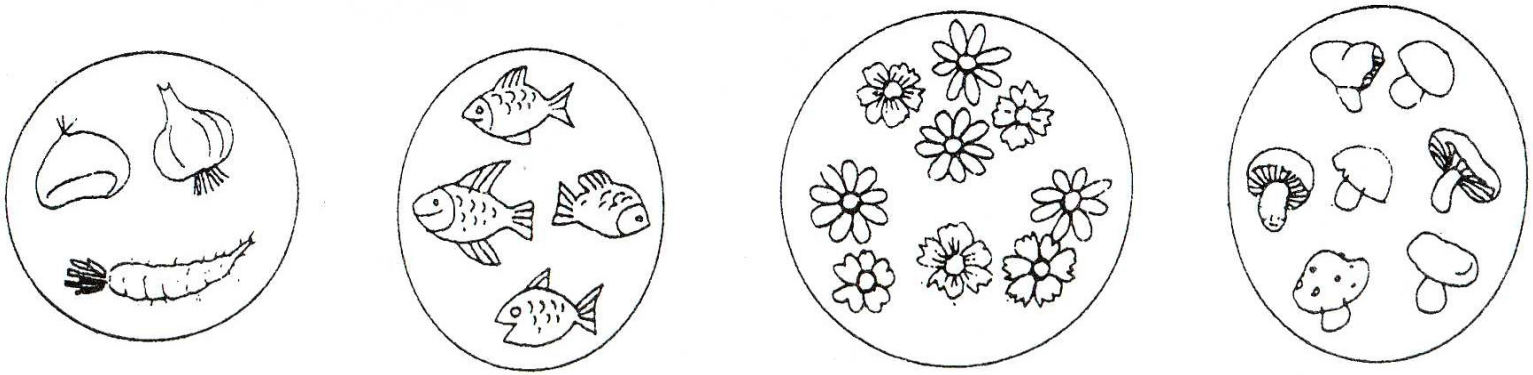

COLLEGA CIASCUN INSIEME COL PROPRIO NUMERO

Tempo a disposizione per la prova: ……

COLORA IL CARTELLINO GIUSTO

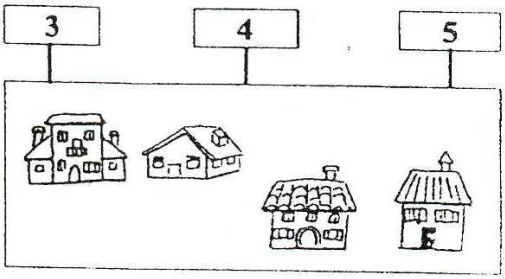

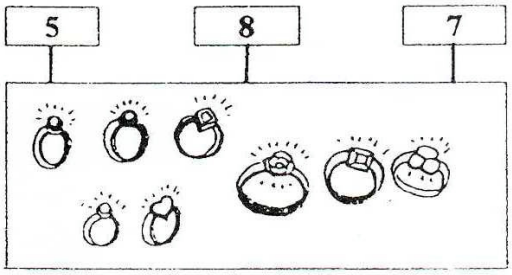

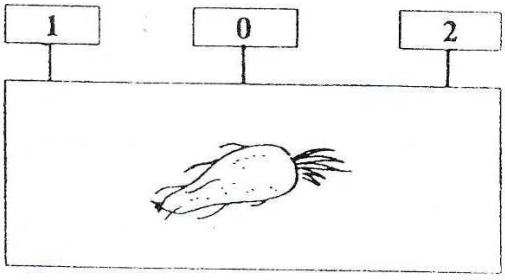

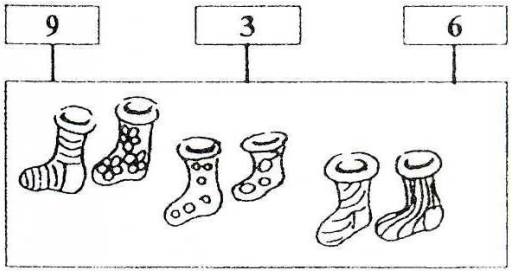

ACCANTO AD OGNI COLLANA SCRIVI IL NUMERO DI PERLE INFILATE

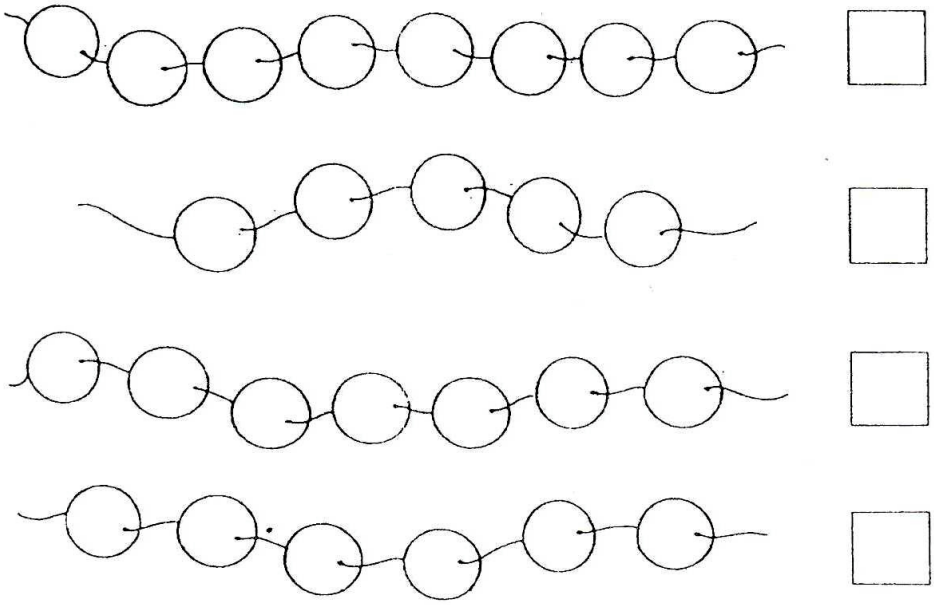

Tempo a disposizione per la prova: ……

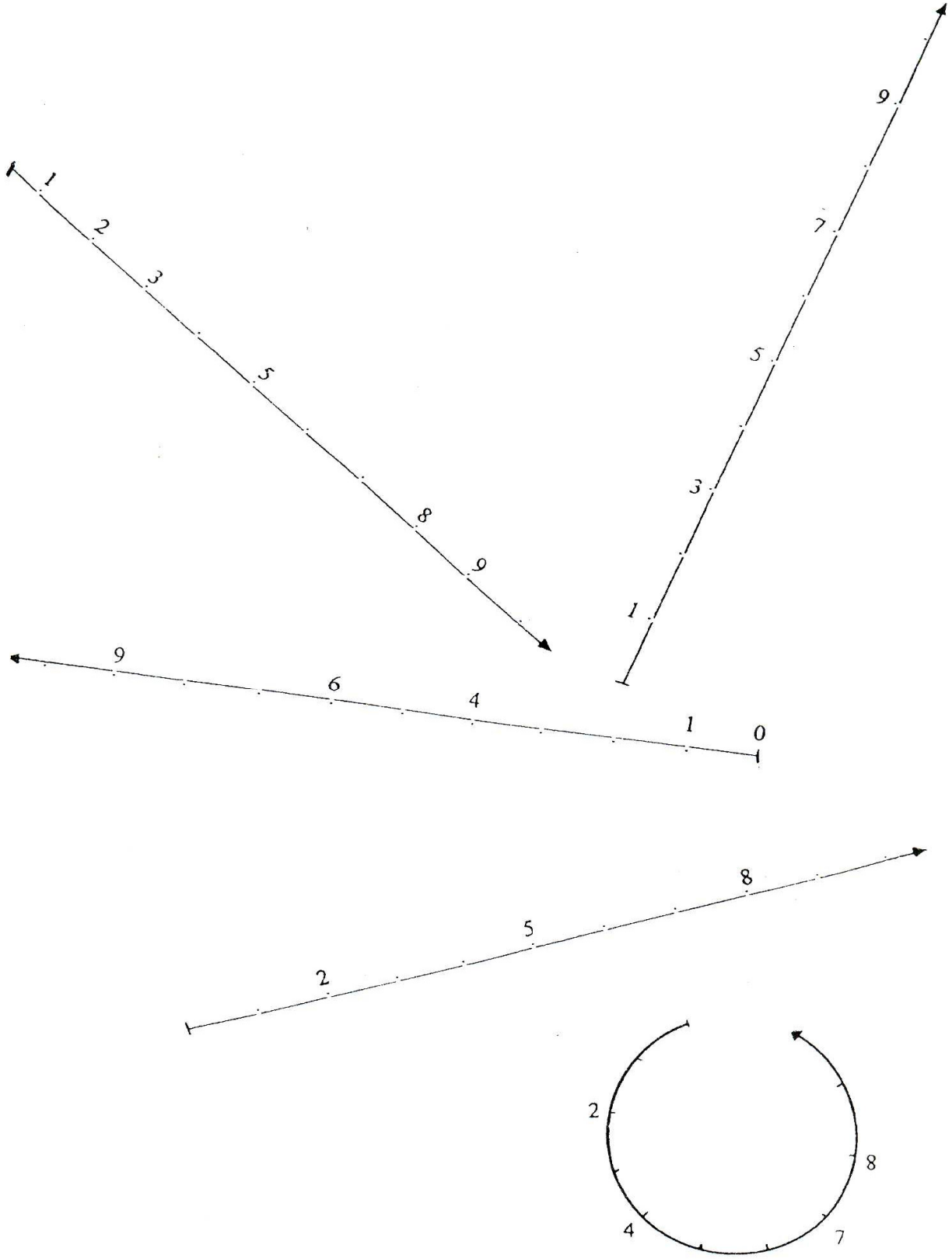

SCRIVI I NUMERI MANCANTI

Tempo a disposizione per la prova: ……..

DAVANTI A OGNI NUMERO SCRIVI QUELLO CHE VIENE SUBITO PRIMA

….. 4	….. 7	….. 9	….. 1	….. 8	….. 5

DIETRO AD OGNI NUMERO SCRIVI QUELLO CHE VIENE SUBITO DOPO

3 …..	8 …..	0 …..	4 …..	1 …..	6 …..

IN OGNI BANDIERINA MANCA IL NUMERO CHE STA "IN MEZZO". SCRIVILO TU.

0 ….. 2	4 ….. 6	1 ….. 3	6 ….. 8

Tempo a disposizione per la prova: ……

COLORA IL PRIMO E IL TERZO

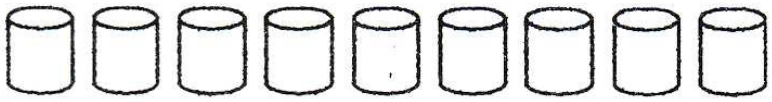

COLORA IL SECONDO E L'OTTAVO

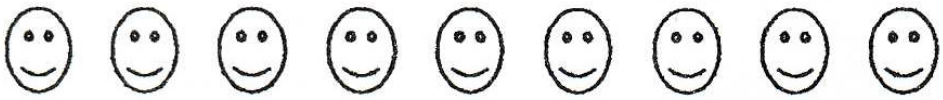

COLORA IL QUARTO E IL SETTIMO

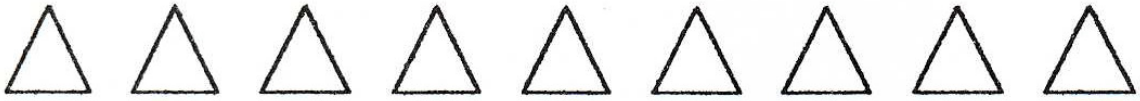

COLORA IL QUINTO E IL SESTO

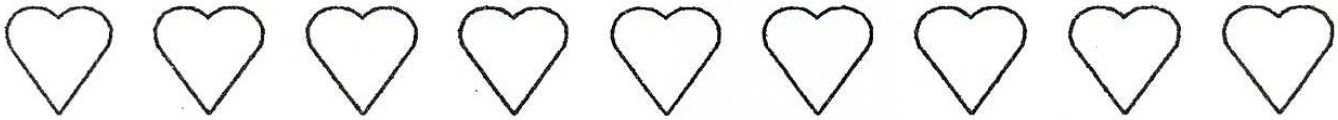

COLORA IL PRIMO E L'OTTAVO

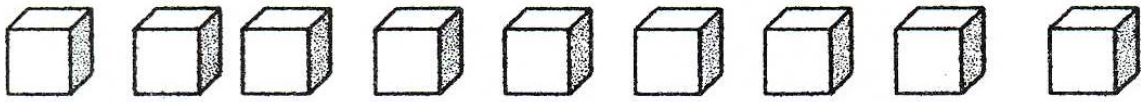

COLORA IL TERZO, IL SESTO ED IL NONO

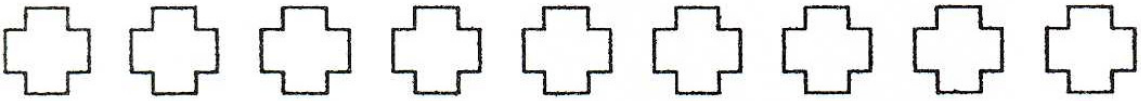