Impariamo ad usare i reticoli

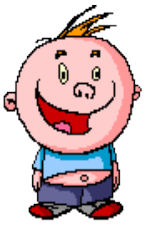

Trova le **coordinate** di ogni disegno e scrivile sul quaderno

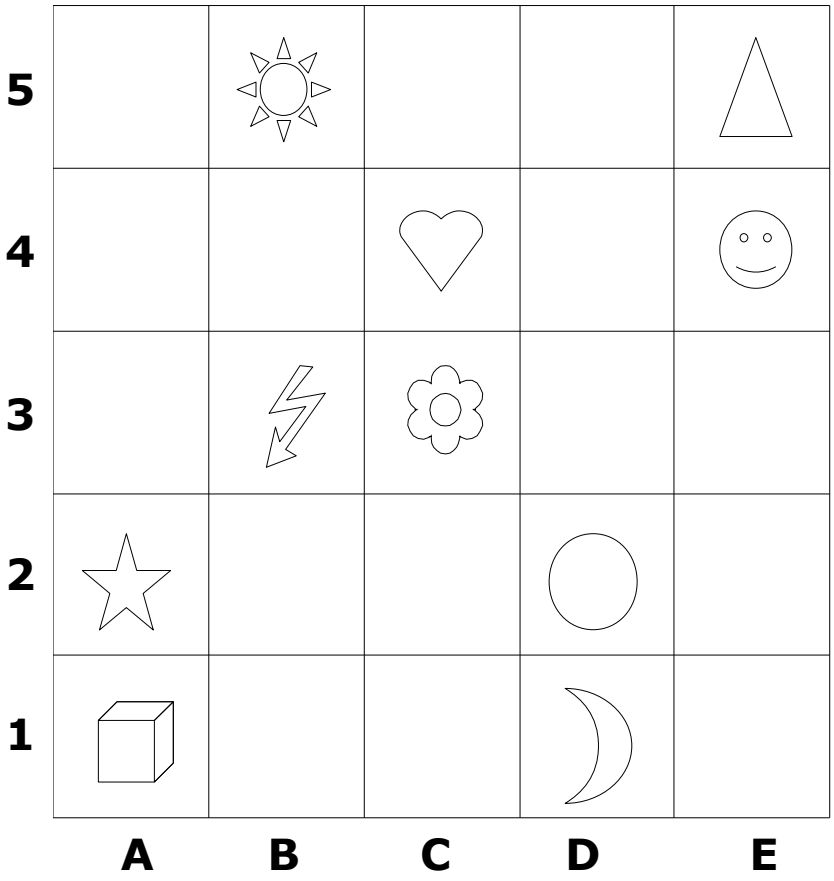